Centre Number	Candidate Number	Name

UNIVERSITY OF CAMBRIDGE INTERNATIONAL EXAMINATIONS
International General Certificate of Secondary Education

CHEMISTRY **0620/03**

Paper 3

May/June 2006

1 hour 15 minutes

Candidates answer on the Question Paper.
No Additional Materials are required.

READ THESE INSTRUCTIONS FIRST

Write your Centre number, candidate number and name in the spaces at the top of this page.
Write in dark blue or black pen.
You may use a pencil for any diagrams, graphs or rough working.
Do not use staples, paper clips, highlighters, glue or correction fluid.

Answer **all** questions.
A copy of the Periodic Table is printed on page 16.

At the end of the examination, fasten all your work securely together.
The number of marks is given in brackets [ ] at the end of each question or part question.

For Examiner's Use	
1	
2	
3	
4	
5	
6	
7	
Total	

This document consists of **16** printed pages.

© UCLES 2006

https://xtremepape.rs/

For Examiner's Use

1 Iron is a transition element.

(a) Which of the following statements about transition elements are correct?

Tick **three** boxes.

The metals are highly coloured e.g. yellow, green, blue. ☐

The metals have low melting points. ☐

Their compounds are highly coloured. ☐

Their compounds are colourless. ☐

The elements and their compounds are often used as catalysts. ☐

They have more than one oxidation state. ☐

[3]

(b) **(i)** In which Period in the Periodic Table is iron to be found?

..... [1]

(ii) Use the Periodic Table to work out the number of protons and the number of neutrons in one atom of iron.

number of protons = ... number of neutrons = ... [1]

(c) Iron is extracted in a blast furnace. The list below gives some of the substances used or formed in the extraction.

carbon monoxide **coke** **iron ore** **limestone** **slag**

(i) Which substance is a mineral containing largely calcium carbonate?

..... [1]

(ii) Which substance is formed when impurities in the ore react with calcium oxide?

..... [1]

(iii) Which substance is also called hematite?

..... [1]

© UCLES 2006

https://xtremepape.rs/

For Examiner's Use

(d) State **two** functions of the coke used in the blast furnace.

.....

..... [2]

(e) Most of the iron is converted into mild steel or stainless steel. Give **one** use for each.

mild steel .....

stainless steel ..... [2]

https://xtremepape.rs/

For Examiner's Use

2 Some reactions of metals **W**, **X**, **Y** and **Z** are given below.

metal	reaction with water	reaction with dilute hydrochloric acid
W	A few bubbles form slowly in cold water.	Vigorous reaction. Gas given off.
X	Vigorous reaction. Metal melts. Gas given off.	Explosive reaction. Should not be attempted.
Y	No reaction.	No reaction.
Z	Does not react with cold water. Hot metal reacts with steam.	Steady fizzing.

(a) Arrange these metals in order of reactivity.

most reactive .....

.....

.....

least reactive ..... [2]

(b) Which of these metals could be

(i) magnesium,

..... [1]

(ii) copper?

..... [1]

https://xtremepape.rs/

(c) The equation for the reaction of **X** with cold water is given below.

$$2\mathbf{X}(s) + 2H_2O(l) \longrightarrow 2\mathbf{X}OH(aq) + H_2(g)$$

(i) Describe the test you would use to show that the gas evolved is hydrogen.

.....

..... [1]

(ii) How could you show that the water contained a compound of the type **X**OH?

.....

..... [2]

(iii) In which group of the Periodic Table does metal **X** belong?

..... [1]

(iv) The ore of **X** is its chloride. Suggest how metal **X** could be extracted from its chloride.

..... [2]

https://xtremepape.rs/

For Examiner's Use

3 **(a)** Four bottles were known to contain aqueous ammonia, dilute hydrochloric acid, sodium hydroxide solution and vinegar, which is dilute ethanoic acid. The bottles had lost their labels. The pH values of the four solutions were 1, 4, 10 and 13.

Complete the table.

solution	pH
aqueous ammonia	
dilute hydrochloric acid	
sodium hydroxide solution	
vinegar	

[2]

(b)

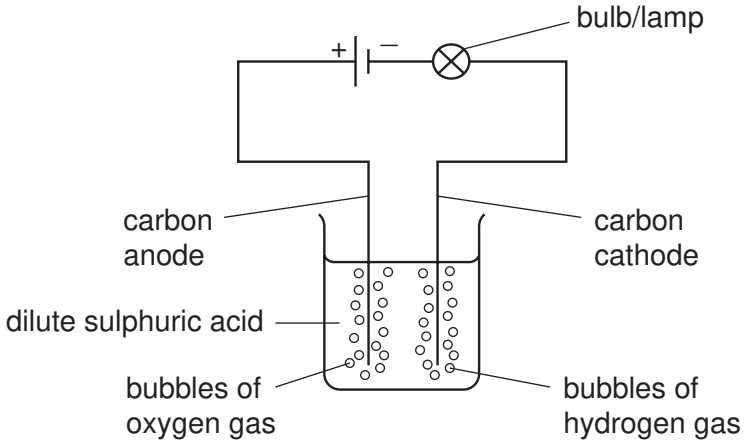

The following apparatus was set up to investigate the electrical conductivity of dilute acids.

Dilute sulphuric acid is a strong acid. If it was replaced by a weak acid, what **two** differences in the observations would you expect to make?

.....

.....

..... [2]

(c) When nitric acid is added to water the following reaction occurs.

$$HNO_3 + H_2O \longrightarrow NO_3^- + H_3O^+$$

Give the name and the formula of the particle which is transferred from nitric acid to water.

name .....

formula ..... [2]

https://xtremepape.rs/

For Examiner's Use

(d) This question is concerned with the following oxides.

aluminium oxide	Al_2O_3
calcium oxide	CaO
carbon dioxide	CO_2
carbon monoxide	CO
magnesium oxide	MgO
sulphur dioxide	SO_2

(i) Which of the above oxides will react with hydrochloric acid but not with aqueous sodium hydroxide?

..... [1]

(ii) Which of the above oxides will react with aqueous sodium hydroxide but not with hydrochloric acid?

..... [1]

(iii) Which of the above oxides will react both with hydrochloric acid and with aqueous sodium hydroxide?

..... [1]

(iv) Which of the above oxides will react neither with hydrochloric acid nor with aqueous sodium hydroxide?

..... [1]

https://xtremepape.rs/

For Examiner's Use

4 The first three elements in Group IV are
carbon,
silicon,
germanium.

(a) The element germanium has a diamond-type structure. Describe the structure of germanium. A diagram is acceptable.

[2]

(b) Unlike diamond, graphite is soft and is a good conductor of electricity.

(i) Explain why graphite has these properties.

.....

.....

..... [3]

(ii) Give a use of graphite that depends on one of these properties.

property .....

use ..... [1]

(c) Carbon dioxide and silicon(IV) oxide have similar formulae but different types of structure.

(i) Give the formulae of these oxides.

..... [1]

(ii) How are their structures different?

.....

..... [2]

(d) All these elements form compounds with hydrogen called hydrides. The saturated hydrides of carbon are the alkanes. Predict the formula of the hydride of germanium which contains two germanium atoms.

..... [1]

© UCLES 2006

https://xtremepape.rs/

For Examiner's Use

5 Sulphuric acid is made by the Contact process in the following sequence of reactions.

sulphur → sulphur dioxide → sulphur trioxide → sulphuric acid

(a) (i) How is sulphur dioxide made from sulphur?

..... [1]

(ii) Sulphur dioxide has other uses.
Why is it used in the manufacture of paper?

..... [1]

(iii) How does it preserve food?

..... [1]

(b) The equation for a stage of the Contact process is

$$2SO_2 + O_2 \rightleftharpoons 2SO_3$$

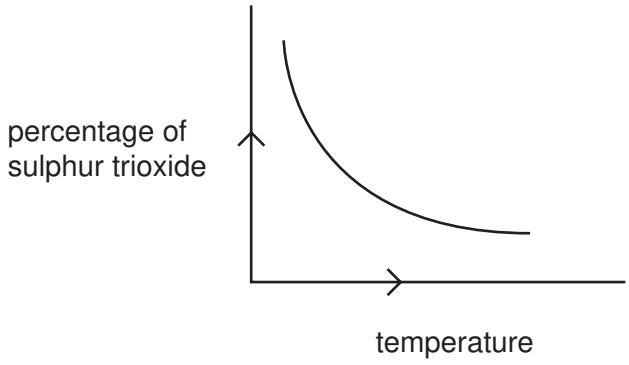

The percentage of sulphur trioxide in the equilibrium mixture varies with temperature.

(i) How does the percentage of sulphur trioxide in the equilibrium mixture vary as the temperature increases? Circle the correct answer.

increases **stays the same** **decreases** [1]

(ii) Is the forward reaction in the equilibrium $2SO_2 + O_2 \rightleftharpoons 2SO_3$ exothermic or endothermic? Give a reason for your choice.

.....

..... [2]

https://xtremepape.rs/

(iii) Explain, mentioning both rate and percentage yield, why the temperature used in the Contact process is 450°C.

.....

..... [2]

(iv) Describe how the sulphur trioxide is changed into concentrated sulphuric acid.

.....

..... [2]

© UCLES 2006

https://xtremepape.rs/

For Examiner's Use

6 **(a)** Exothermic reactions produce heat energy.

An important fuel is methane, natural gas. The equation for its combustion is as follows.

$$CH_4 + 2O_2 \longrightarrow CO_2 + 2H_2O$$

(i) In chemical reactions bonds are broken and new bonds are formed.
Using this reaction give an example of

a bond that is broken, ...

a bond that is formed. ..... [2]

(ii) Explain, using the idea of bonds forming and breaking, why this reaction is exothermic, that is it produces heat energy.

.....

..... [2]

(b) Some radioactive isotopes are used as nuclear fuels.

(i) Give the symbol and the nucleon number of an isotope that is used as a nuclear fuel.

..... [2]

(ii) Give another use of radioactive isotopes.

..... [1]

https://xtremepape.rs/

For Examiner's Use

(c) Cell reactions are both exothermic and redox. They produce electrical energy as well as heat energy.

(i)

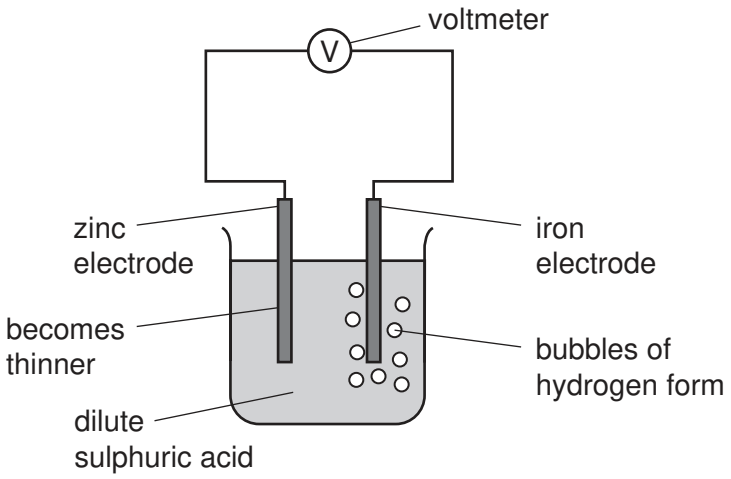

The diagram shows a simple cell.

Which substance in this cell is the reductant and which ion is the oxidant?

reductant .....

oxidant ..... [2]

(ii) How could the voltage of this cell be increased?

..... [1]

(iii) What is the important large scale use, relating to iron and steel, of this type of cell reaction?

..... [1]

https://xtremepape.rs/

(d)

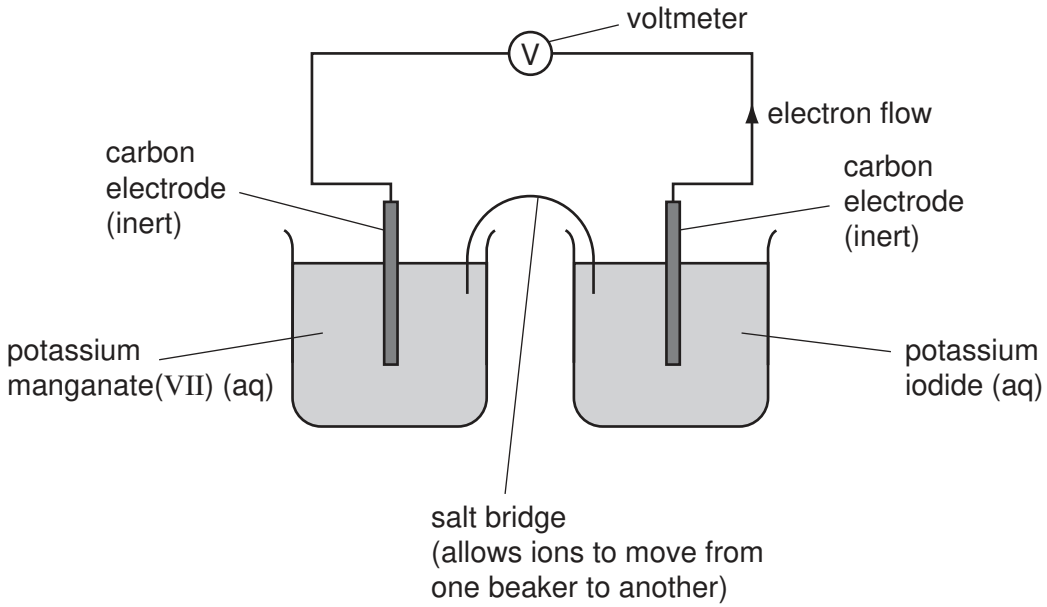

Cells can be set up with inert electrodes and the electrolytes as oxidant and reductant.

The potassium manganate(VII) is the oxidant and the potassium iodide is the reductant.

(i) Describe the colour change that would be observed in the left hand beaker.

..... [2]

(ii) Write an ionic equation for the reaction in the right hand beaker.

..... [2]

https://xtremepape.rs/

For Examiner's Use

7 The fractional distillation of crude oil usually produces large quantities of the heavier fractions. The market demand is for the lighter fractions and for the more reactive alkenes. The heavier fractions are cracked to form smaller alkanes and alkenes as in the following example.

$$\underset{\text{octane}}{C_8H_{18}} \longrightarrow \underset{\text{butane}}{C_4H_{10}} + \underset{\text{butenes}}{C_4H_8}$$

(a) (i) Write a different equation for the cracking of octane.

$C_8H_{18} \longrightarrow$ ..... + ... [1]

(ii) The cracking of octane can produce isomers with the molecular formula C_4H_8. Draw the structural formulae of two of these isomers.

[2]

(b) (i) Give the essential condition for the reaction between chlorine and butane.

..... [1]

(ii) What type of reaction is this?

..... [1]

(iii) This reaction produces a mixture of products. Give the names of **two** products that contain four carbon atoms per molecule.

..... and ..... [2]

https://xtremepape.rs/

(c) Alkenes are more reactive than alkanes and are used to make a range of organic chemicals. Propene, $CH_3–CH=CH_2$, is made by cracking. Give the structural formula of the addition product when propene reacts with the following.

(i) water

[1]

(ii) bromine

[1]

(d) Propene reacts with hydrogen iodide to form 2-iodopropane.

$$CH_3–CH=CH_2 \quad + \quad HI \longrightarrow CH_3–CHI–CH_3$$

1.4 g of propene produced 4.0 g of 2-iodopropane.

Calculate the percentage yield.

moles of $CH_3–CH=CH_2$ reacted = ...

maximum moles of $CH_3–CHI–CH_3$ that could be formed = ...

mass of one mole of $CH_3–CHI–CH_3$ = 170 g

maximum mass of 2-iodopropane that could be formed = ...

percentage yield .....% [4]

Permission to reproduce items where third-party owned material protected by copyright is included has been sought and cleared where possible. Every reasonable effort has been made by the publisher (UCLES) to trace copyright holders, but if any items requiring clearance have unwittingly been included, the publisher will be pleased to make amends at the earliest possible opportunity.

University of Cambridge International Examinations is part of the University of Cambridge Local Examinations Syndicate (UCLES), which is itself a department of the University of Cambridge.

© UCLES 2006

https://xtremepape.rs/

DATA SHEET
The Periodic Table of the Elements

Group I	Group II											Group III	Group IV	Group V	Group VI	Group VII	Group 0
							1 **H** Hydrogen 1										4 **He** Helium 2
7 **Li** Lithium 3	9 **Be** Beryllium 4											11 **B** Boron 5	12 **C** Carbon 6	14 **N** Nitrogen 7	16 **O** Oxygen 8	19 **F** Fluorine 9	20 **Ne** Neon 10
23 **Na** Sodium 11	24 **Mg** Magnesium 12											27 **Al** Aluminium 13	28 **Si** Silicon 14	31 **P** Phosphorus 15	32 **S** Sulphur 16	35.5 **Cl** Chlorine 17	40 **Ar** Argon 18
39 **K** Potassium 19	40 **Ca** Calcium 20	45 **Sc** Scandium 21	48 **Ti** Titanium 22	51 **V** Vanadium 23	52 **Cr** Chromium 24	55 **Mn** Manganese 25	56 **Fe** Iron 26	59 **Co** Cobalt 27	59 **Ni** Nickel 28	64 **Cu** Copper 29	65 **Zn** Zinc 30	70 **Ga** Gallium 31	73 **Ge** Germanium 32	75 **As** Arsenic 33	79 **Se** Selenium 34	80 **Br** Bromine 35	84 **Kr** Krypton 36
85 **Rb** Rubidium 37	88 **Sr** Strontium 38	89 **Y** Yttrium 39	91 **Zr** Zirconium 40	93 **Nb** Niobium 41	96 **Mo** Molybdenum 42	**Tc** Technetium 43	101 **Ru** Ruthenium 44	103 **Rh** Rhodium 45	106 **Pd** Palladium 46	108 **Ag** Silver 47	112 **Cd** Cadmium 48	115 **In** Indium 49	119 **Sn** Tin 50	122 **Sb** Antimony 51	128 **Te** Tellurium 52	127 **I** Iodine 53	131 **Xe** Xenon 54
133 **Cs** Caesium 55	137 **Ba** Barium 56	139 **La** Lanthanum 57 *	178 **Hf** Hafnium 72	181 **Ta** Tantalum 73	184 **W** Tungsten 74	186 **Re** Rhenium 75	190 **Os** Osmium 76	192 **Ir** Iridium 77	195 **Pt** Platinum 78	197 **Au** Gold 79	201 **Hg** Mercury 80	204 **Tl** Thallium 81	207 **Pb** Lead 82	209 **Bi** Bismuth 83	**Po** Polonium 84	**At** Astatine 85	**Rn** Radon 86
Fr Francium 87	226 **Ra** Radium 88	227 **Ac** Actinium 89 †															

140 **Ce** Cerium 58	141 **Pr** Praseodymium 59	144 **Nd** Neodymium 60	**Pm** Promethium 61	150 **Sm** Samarium 62	152 **Eu** Europium 63	157 **Gd** Gadolinium 64	159 **Tb** Terbium 65	162 **Dy** Dysprosium 66	165 **Ho** Holmium 67	167 **Er** Erbium 68	169 **Tm** Thulium 69	173 **Yb** Ytterbium 70	175 **Lu** Lutetium 71
232 **Th** Thorium 90	**Pa** Protactinium 91	238 **U** Uranium 92	**Np** Neptunium 93	**Pu** Plutonium 94	**Am** Americium 95	**Cm** Curium 96	**Bk** Berkelium 97	**Cf** Californium 98	**Es** Einsteinium 99	**Fm** Fermium 100	**Md** Mendelevium 101	**No** Nobelium 102	**Lr** Lawrencium 103

*58-71 Lanthanoid series
†90-103 Actinoid series

Key

a **X** b	a = relative atomic mass **X** = atomic symbol b = proton (atomic) number

The volume of one mole of any gas is 24 dm^3 at room temperature and pressure (r.t.p.).

© UCLES 2006

https://xtremepape.rs/